02 Jul 2020

H.W. Literacy

Join the dots to make sleeping lines.

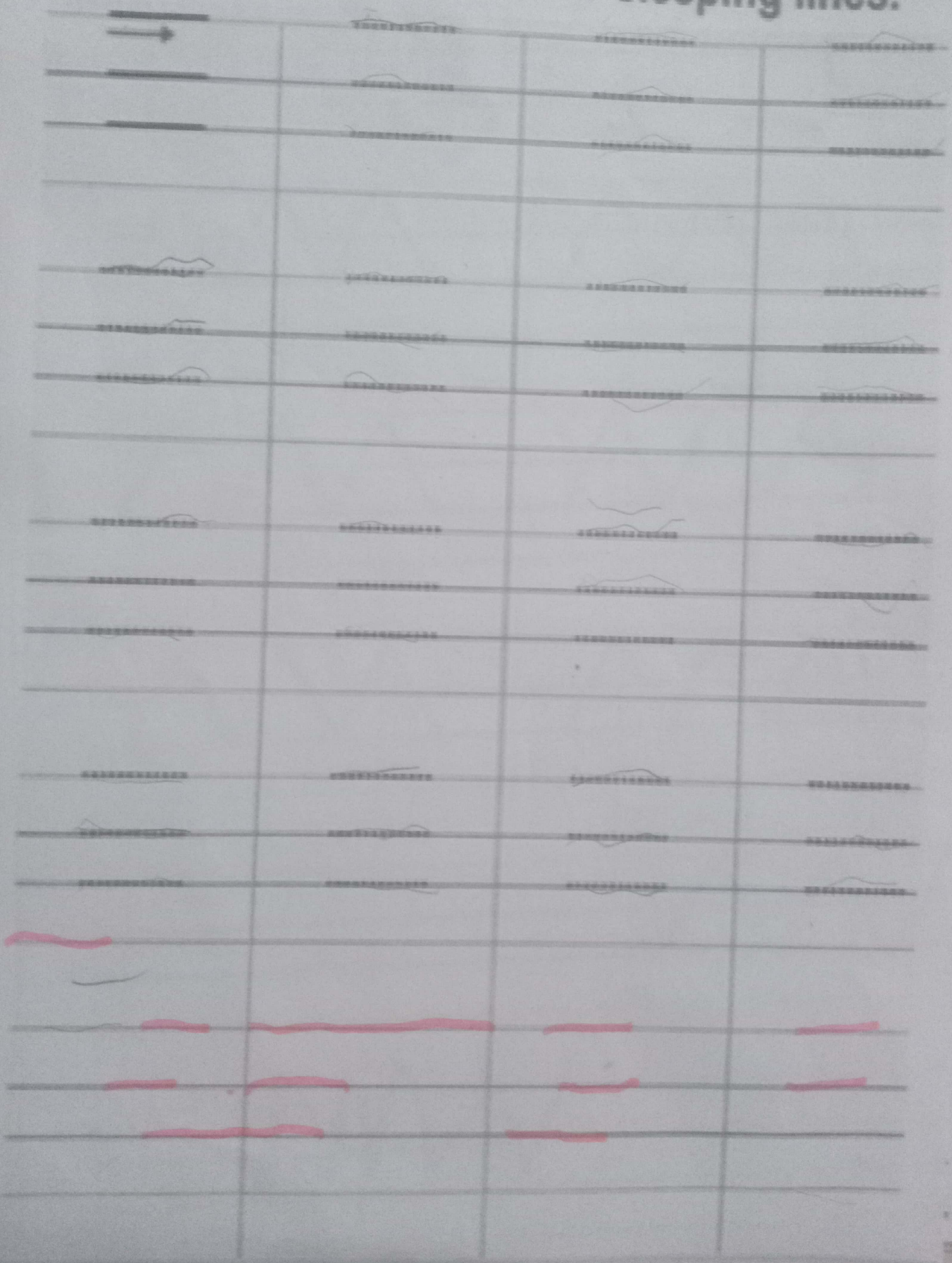

02 Jul 2020

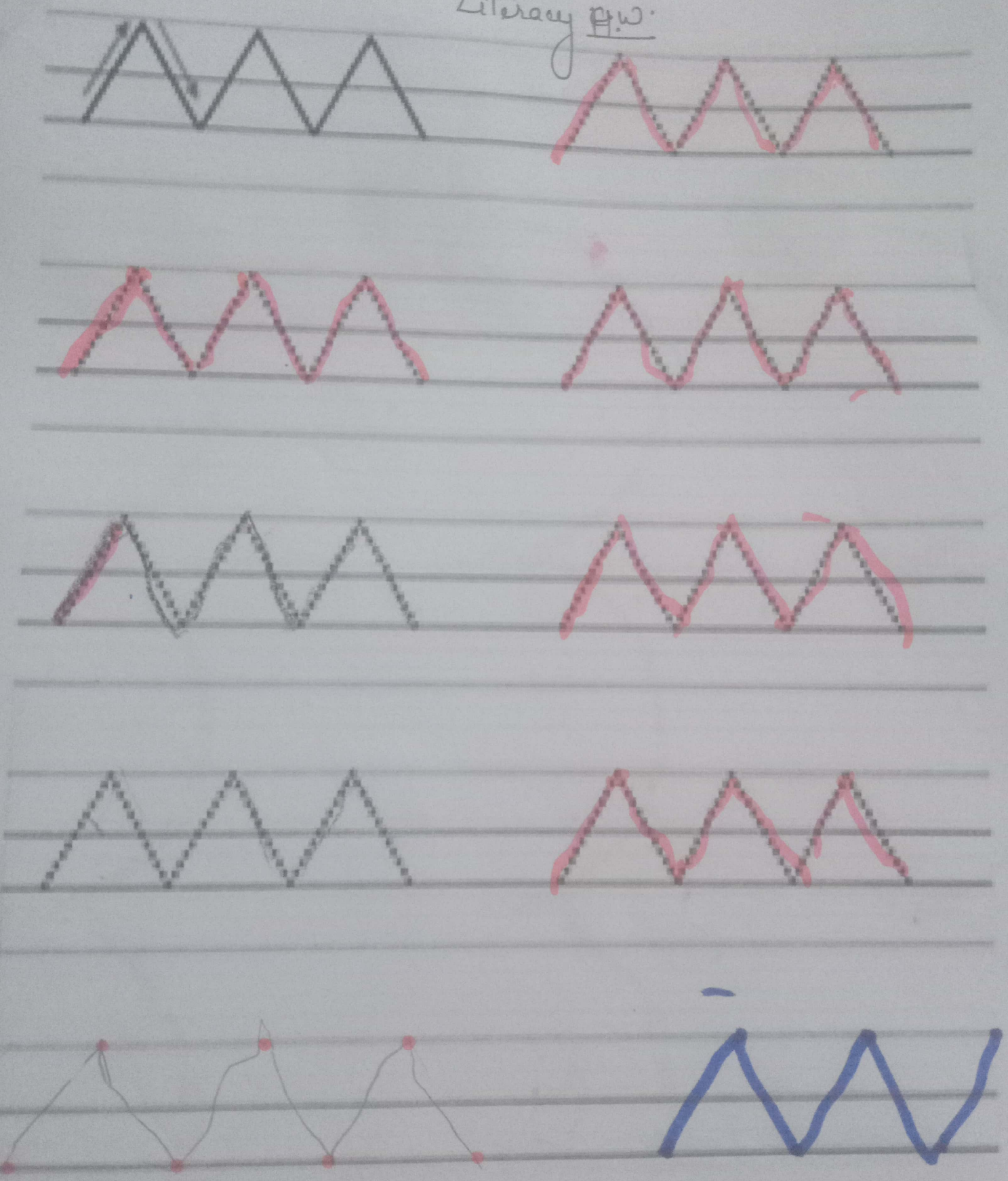

Literacy H.W.

02 Jul 2020

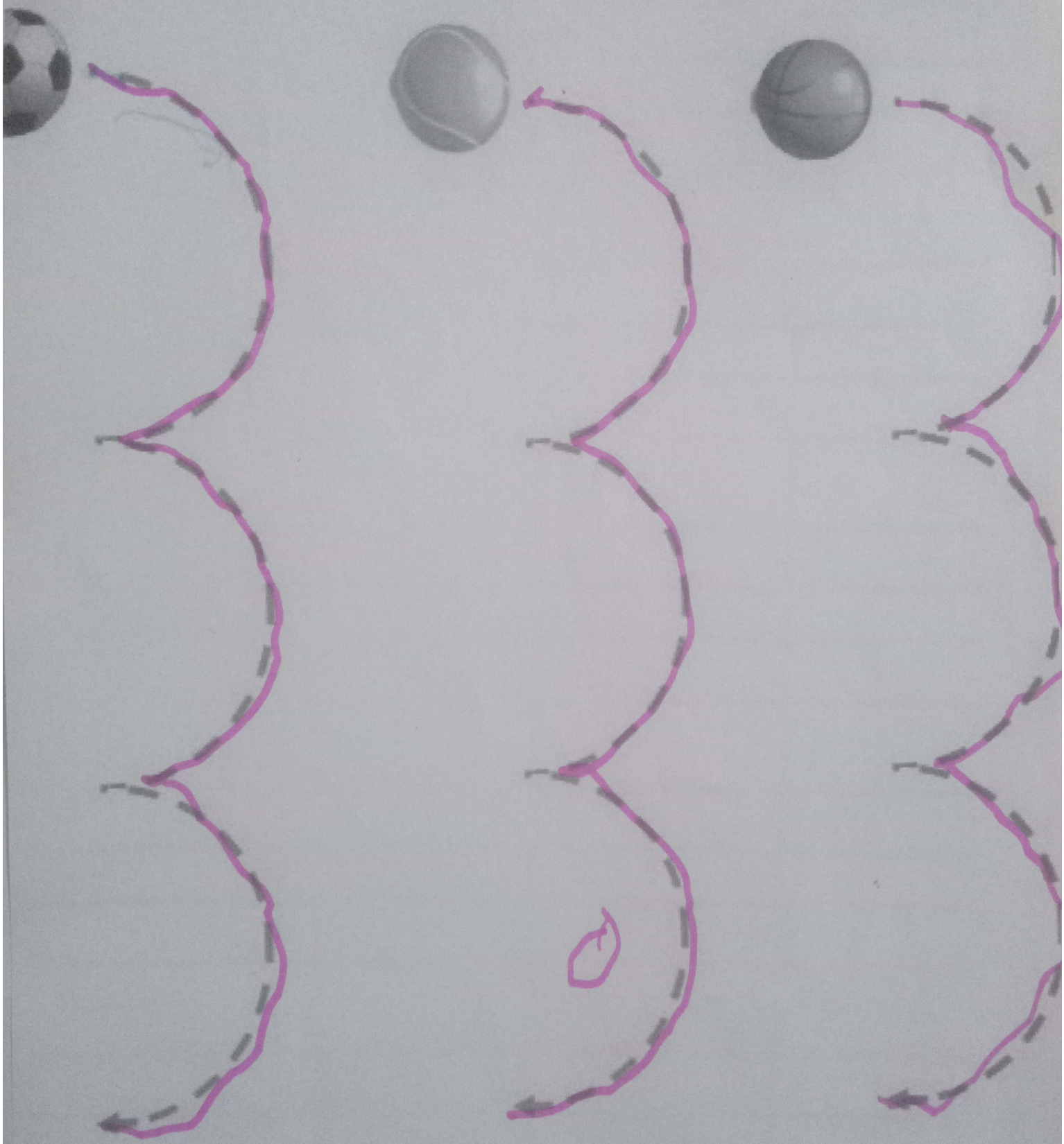

Literacy H.W.

02 Jul 2020

Numeracy CW.

What's the Count?

Count the number of objects in each set and circle the correct numeral.

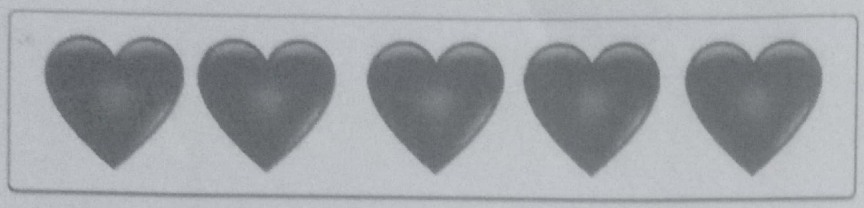

5 2 3

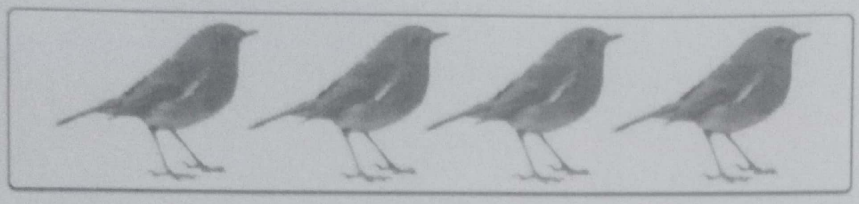

1 6 4

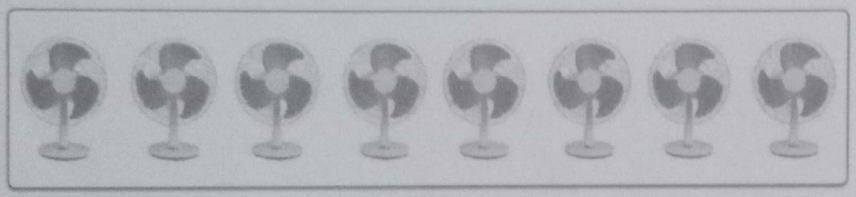

2 9 8

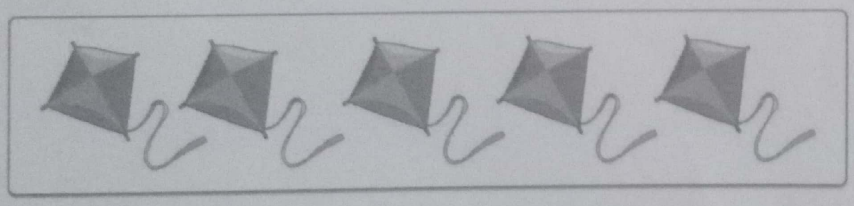

7 5 6

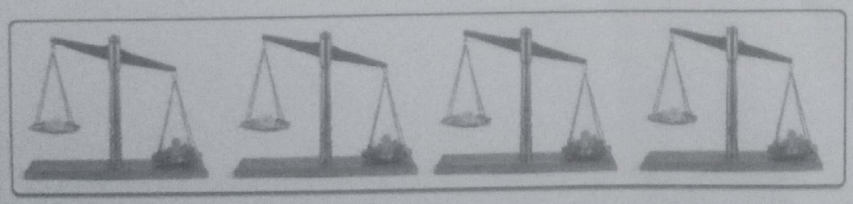

1 4 2

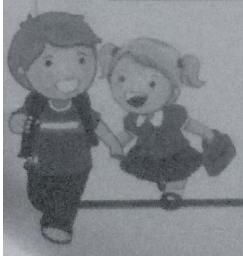